edufichas

Recursos educativos

Cuaderno de actividades

Ejercicios de primavera

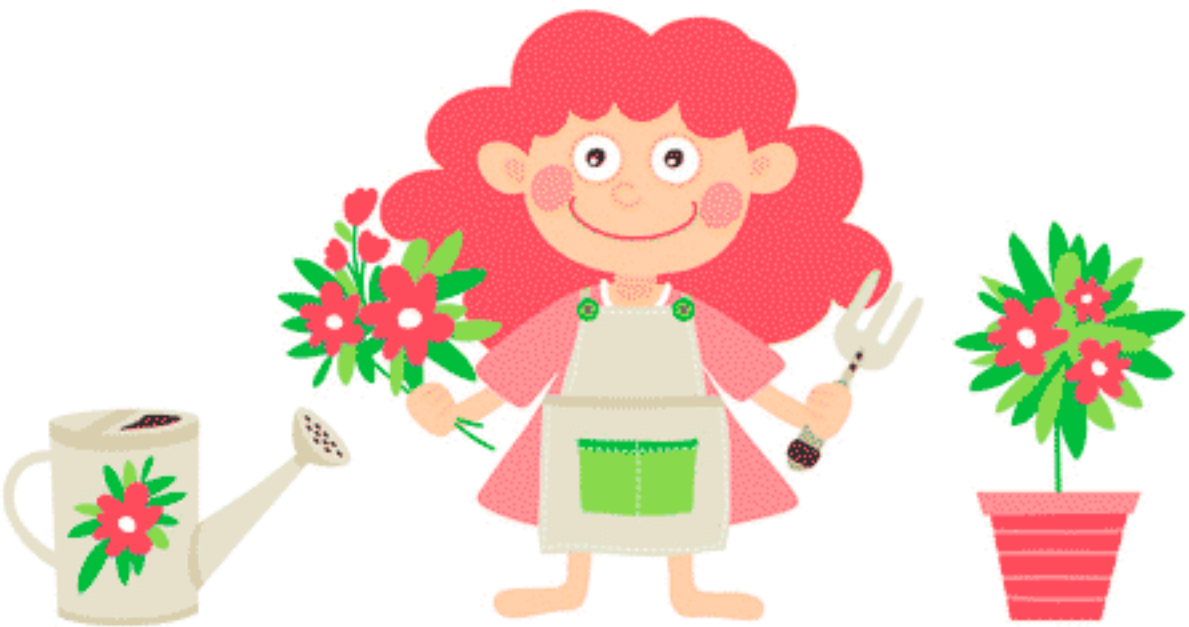

www.edufichas.com

Nombre:_____

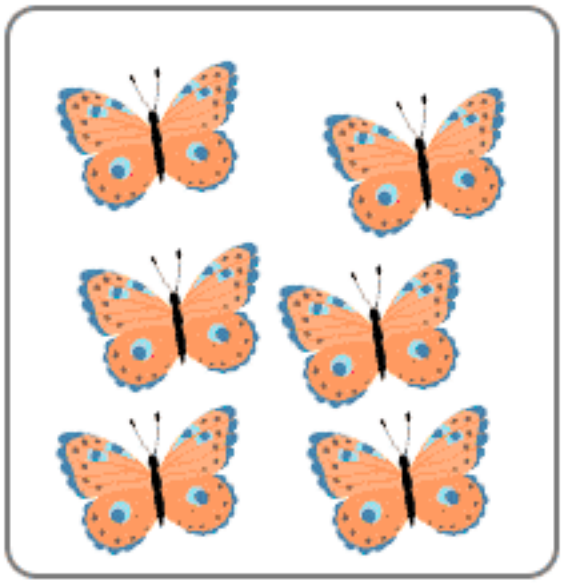

6 5 7

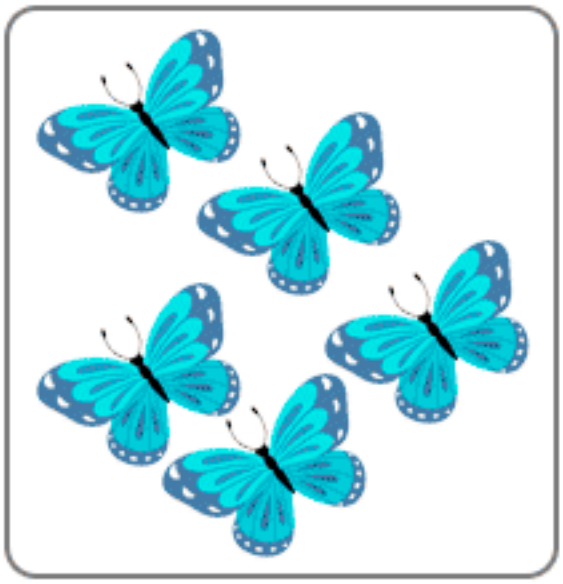

4 6 5

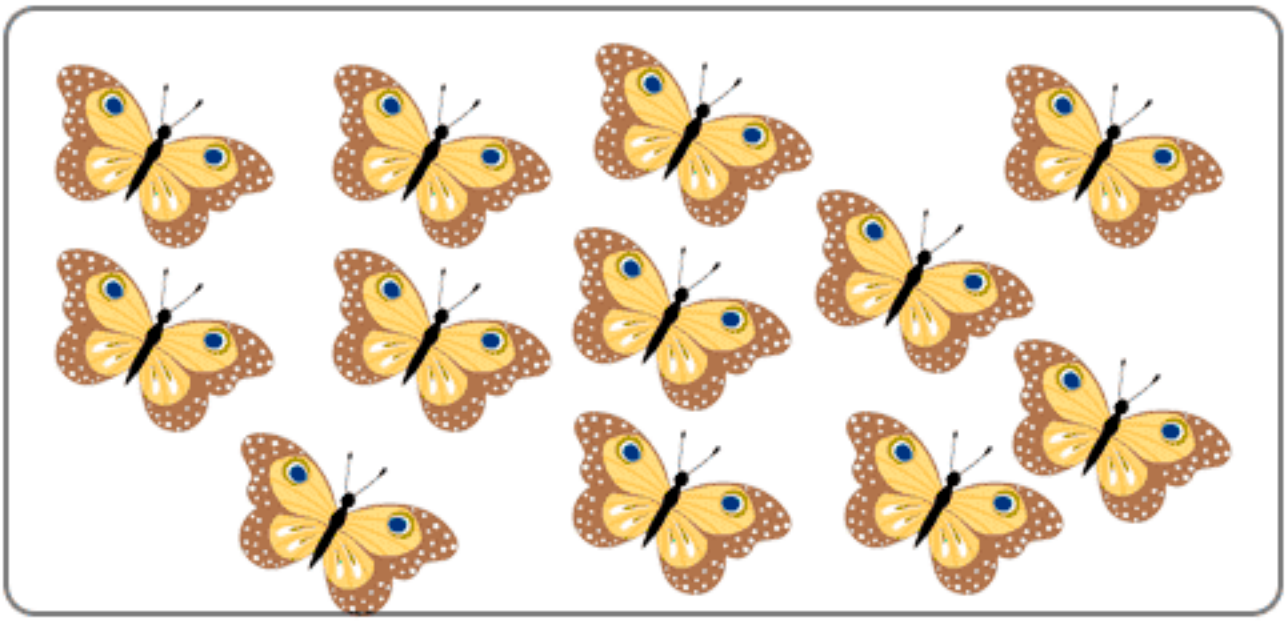

15 13 12 16

Nombre:_____

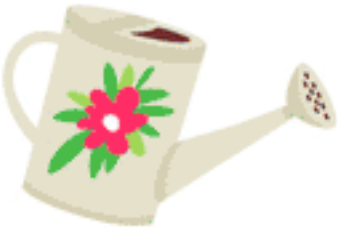

r __ g __ d __ r __

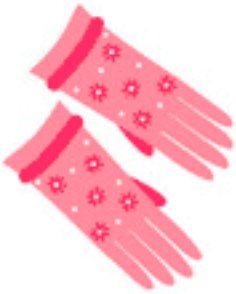

g __ __ n t __ s

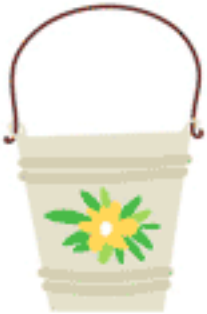

c __ b __

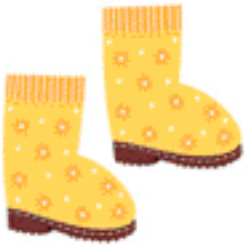

b __ t __ s

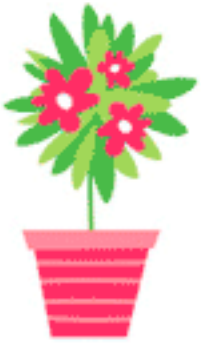

p l __ n t __

Nombre: _____

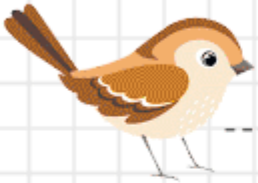

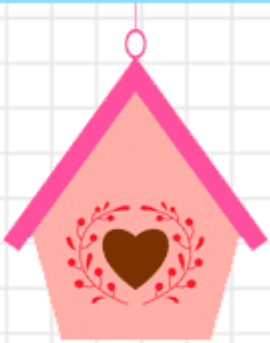

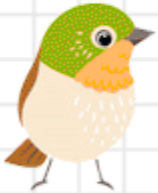

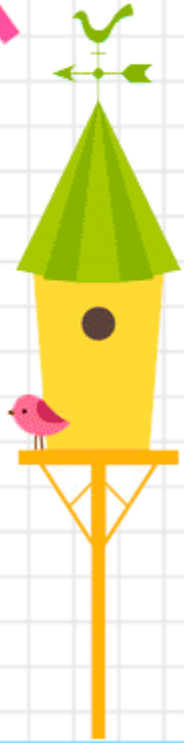

Nombre: _____

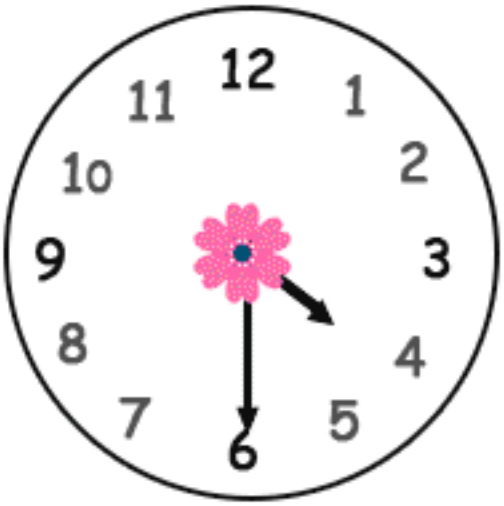

Relaciona con una flecha, cada reloj con su hora en digital.

15:45

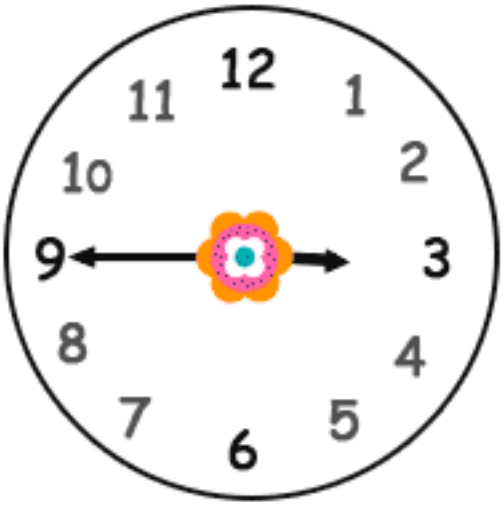

4:30

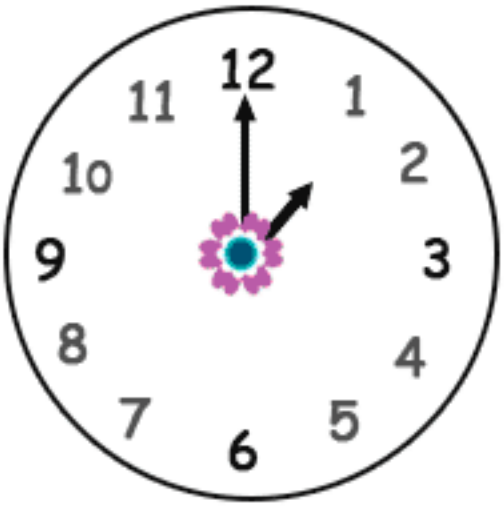

13:00

Nombre:_____

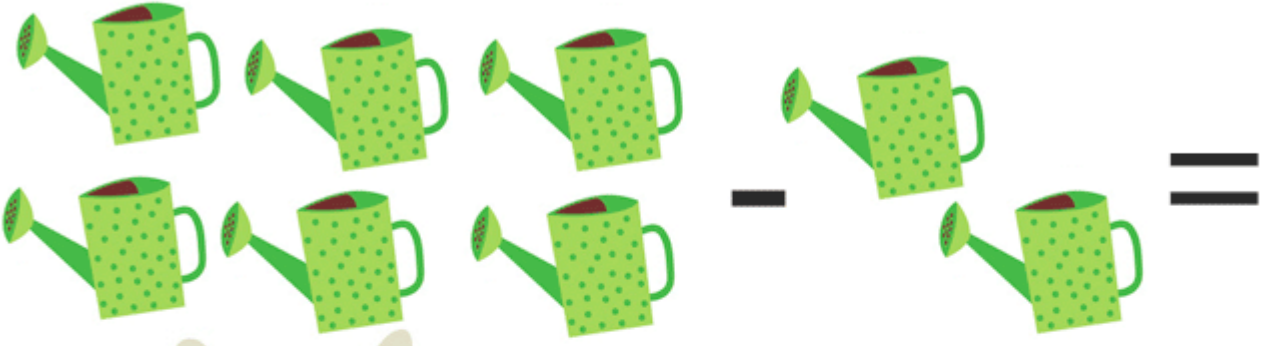

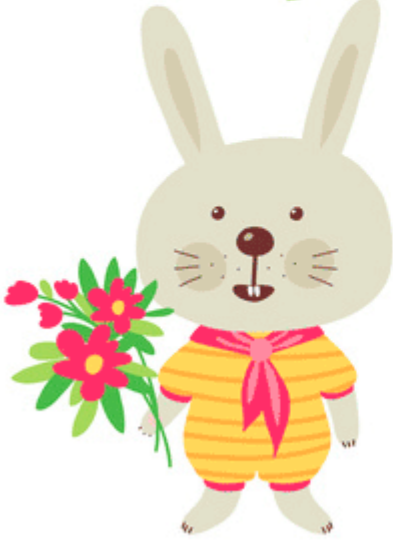

9 - 6 =

8 - 5 =

6 - 3 =

8 - 1 =

6 - 5 =

9 - 4 =

8 - 2 =

8 - 4 =

edu fichas

Nombre:_____

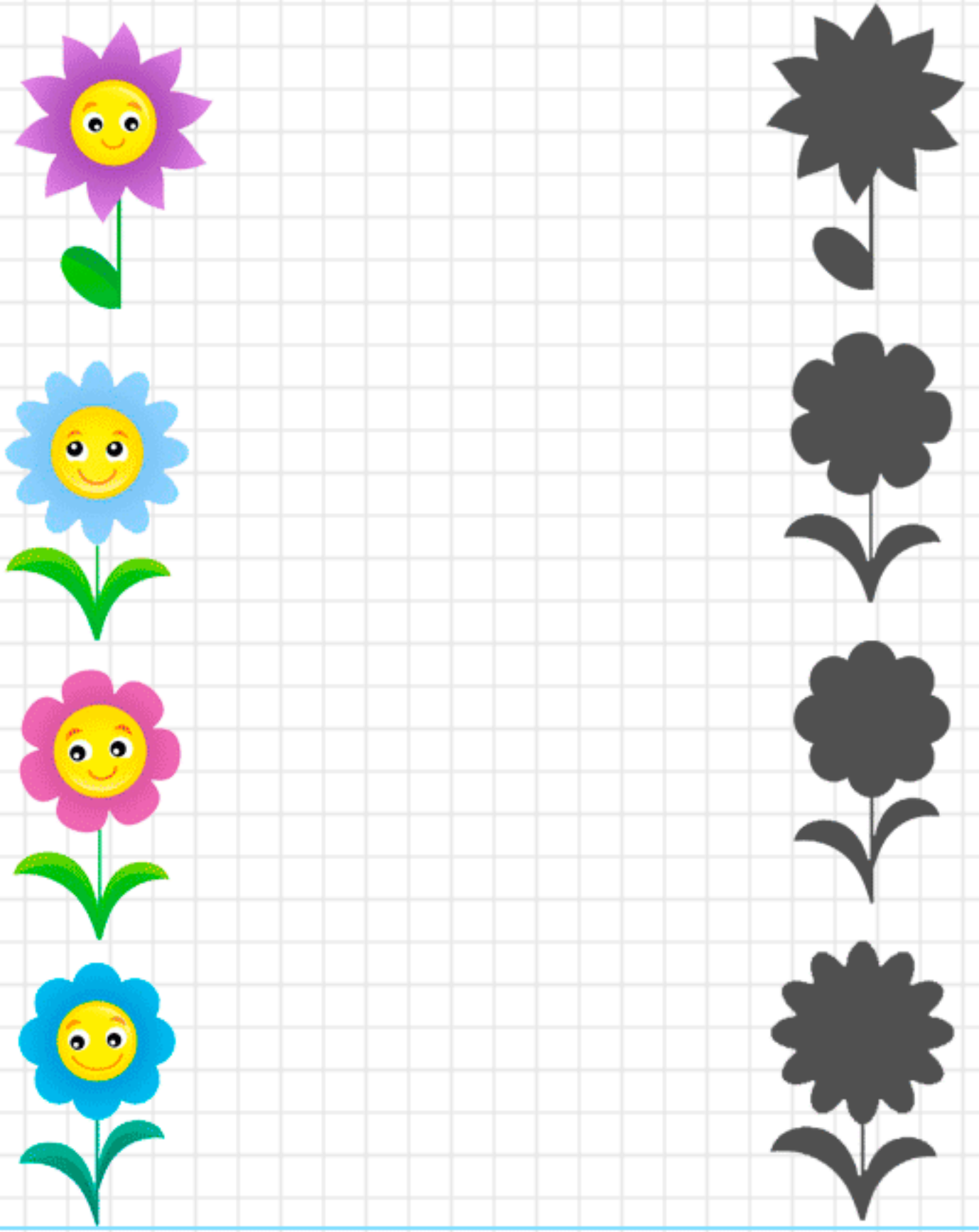

Nombre:_____

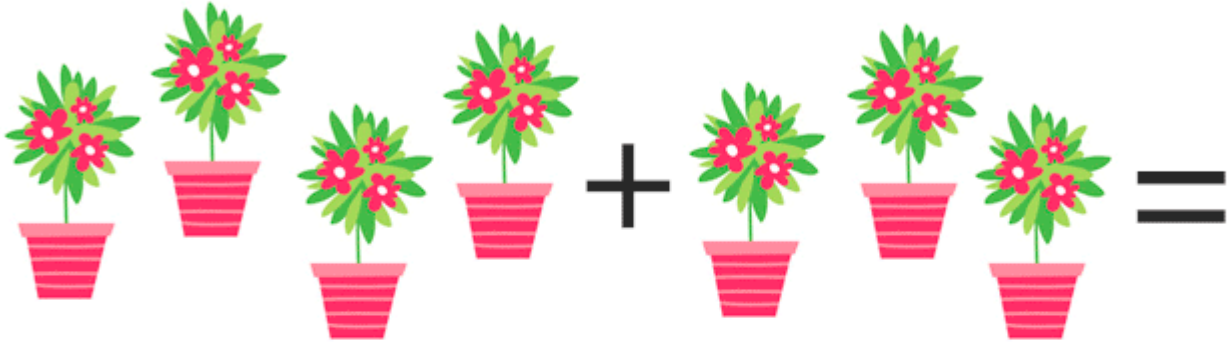

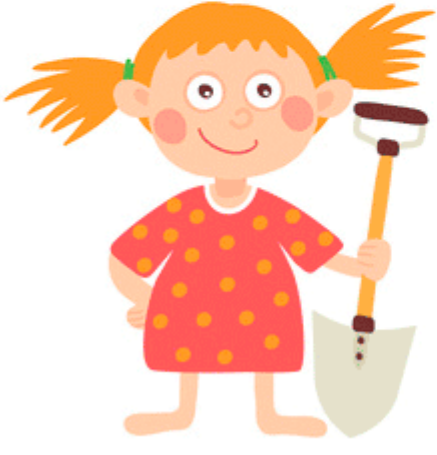

6 + 4 =	6 + 5 =
4 + 2 =	8 + 3 =
9 + 1 =	7 + 7 =
1 + 8 =	9 + 2 =

Nombre:_____

Rodea los que son iguales:

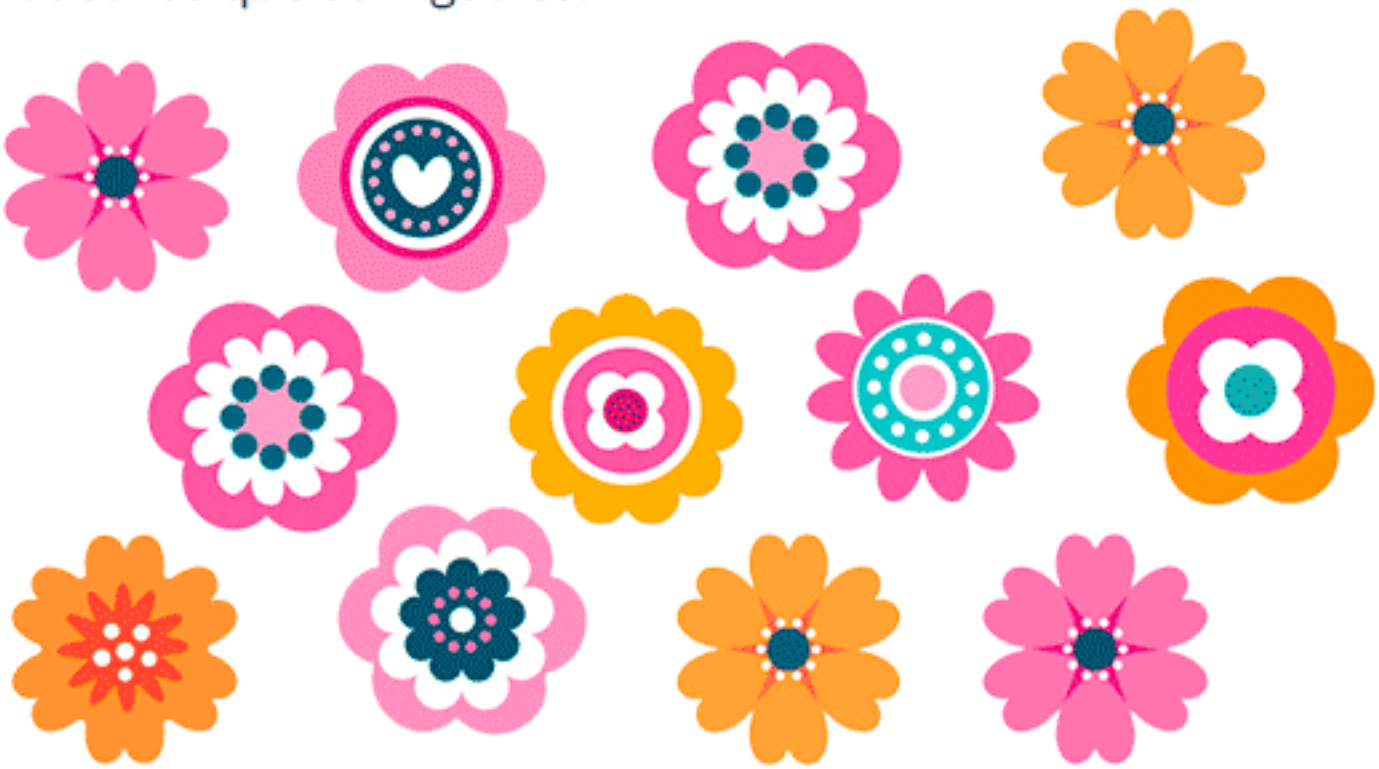

Rodea los que son diferentes (no hay otro igual):

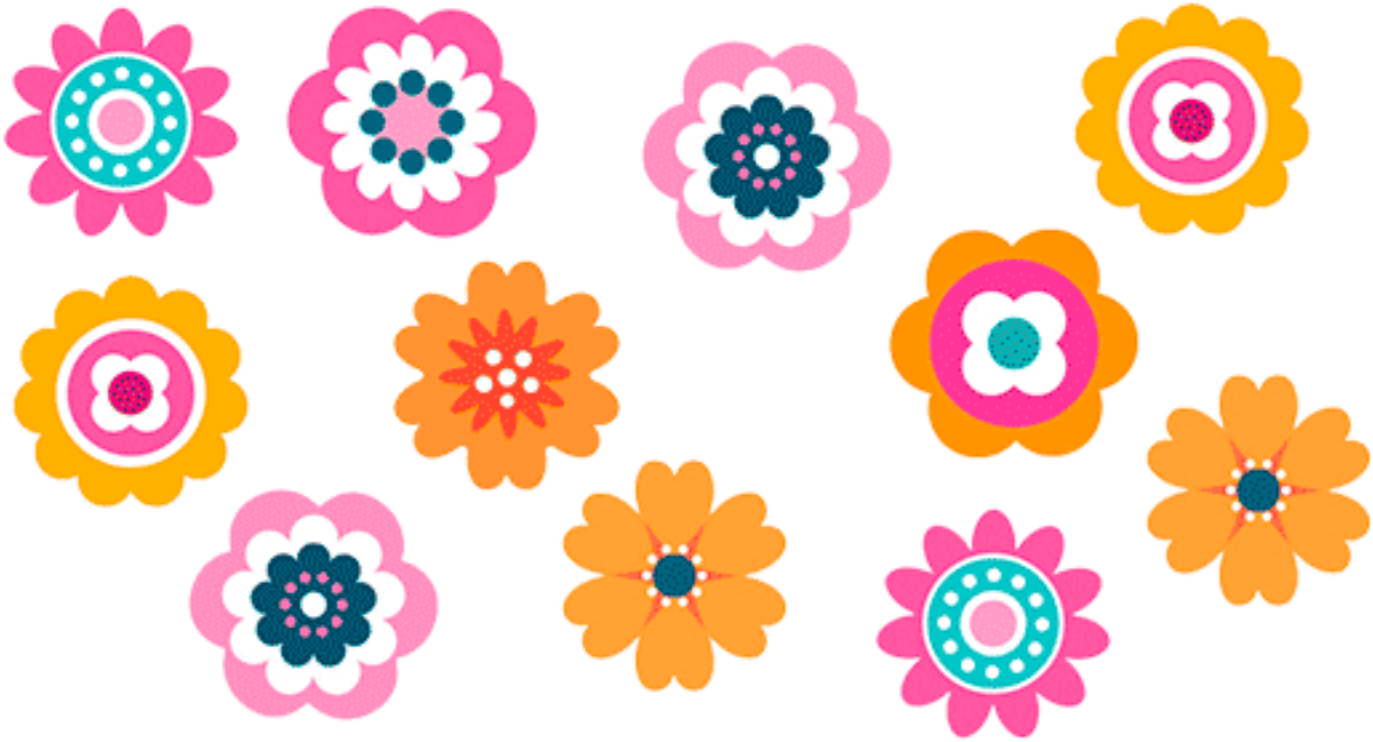

Nombre:_____

Series lógicas con colores:

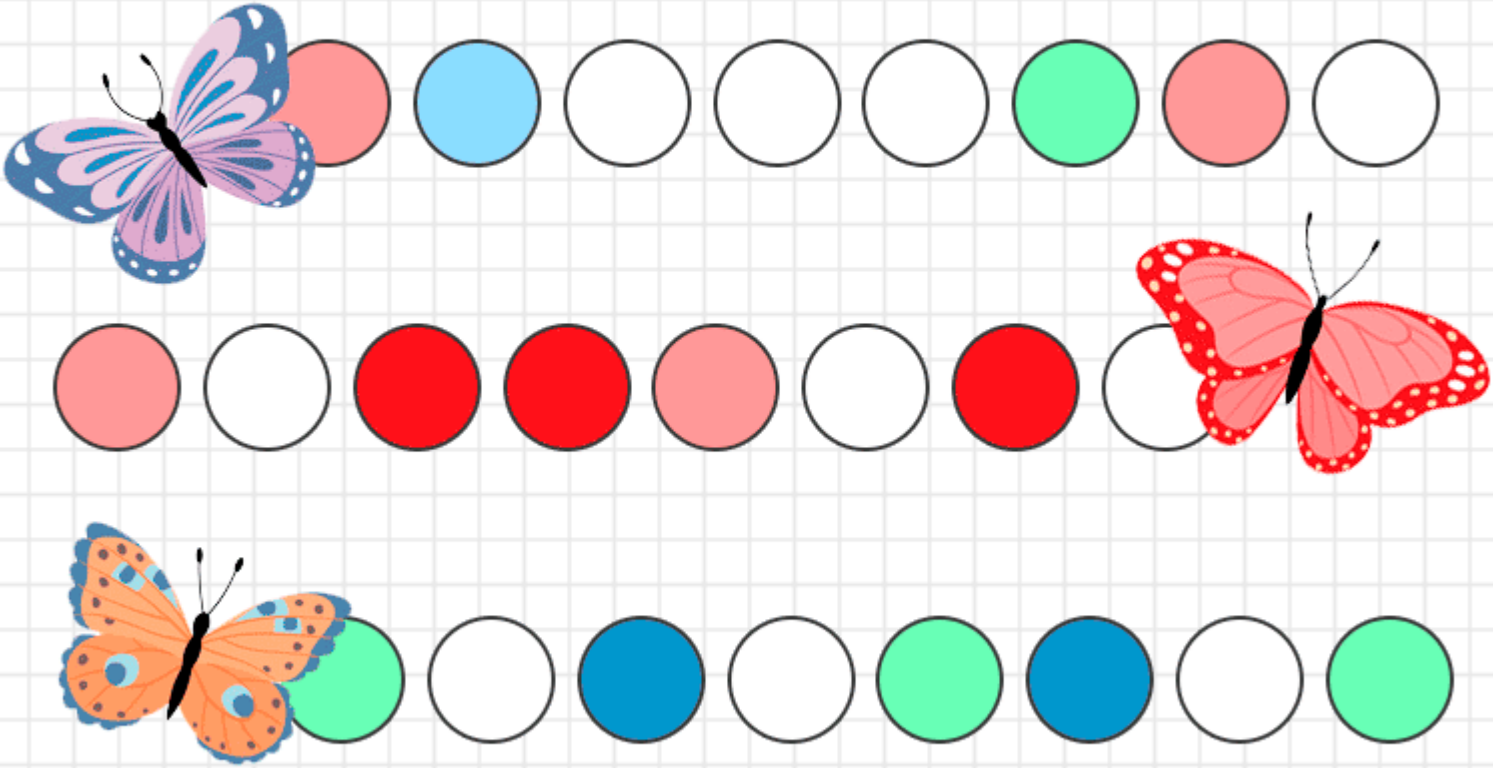

Nombre:_____

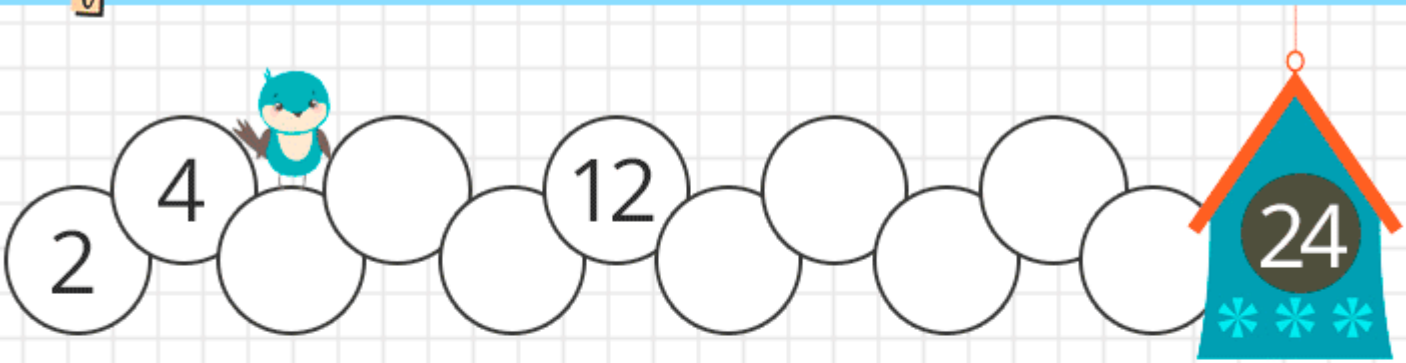

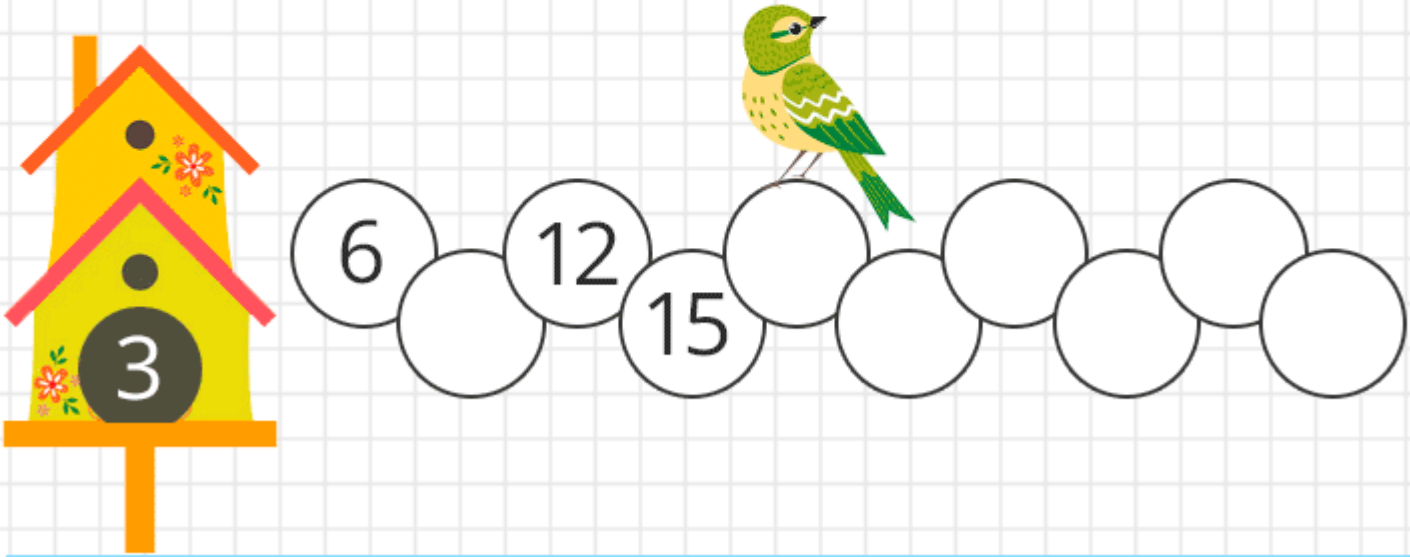

Nombre:_____

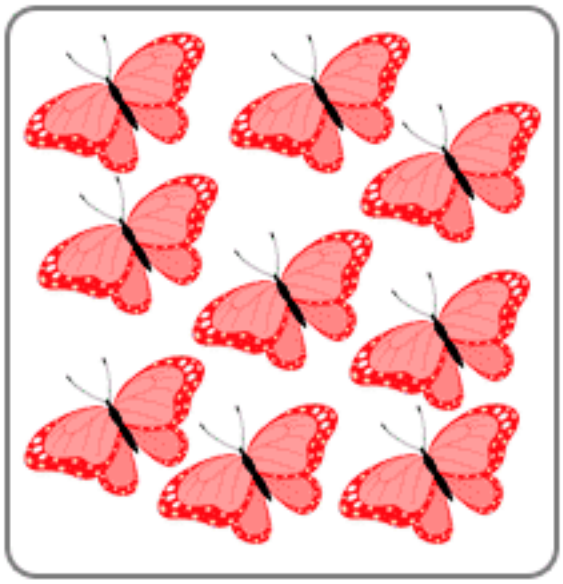

9 8 7

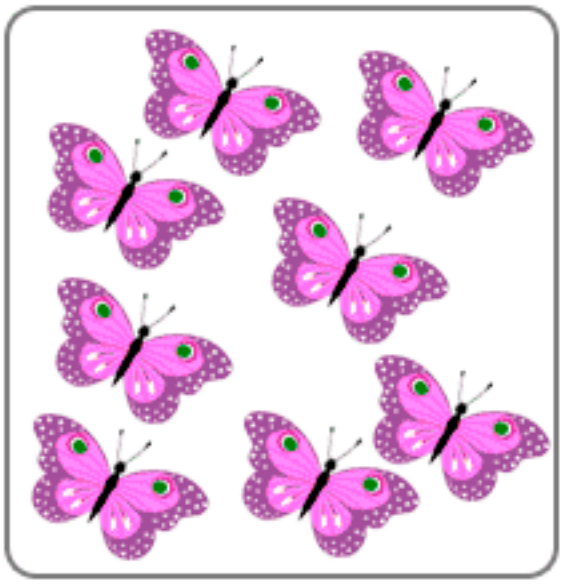

7 6 8

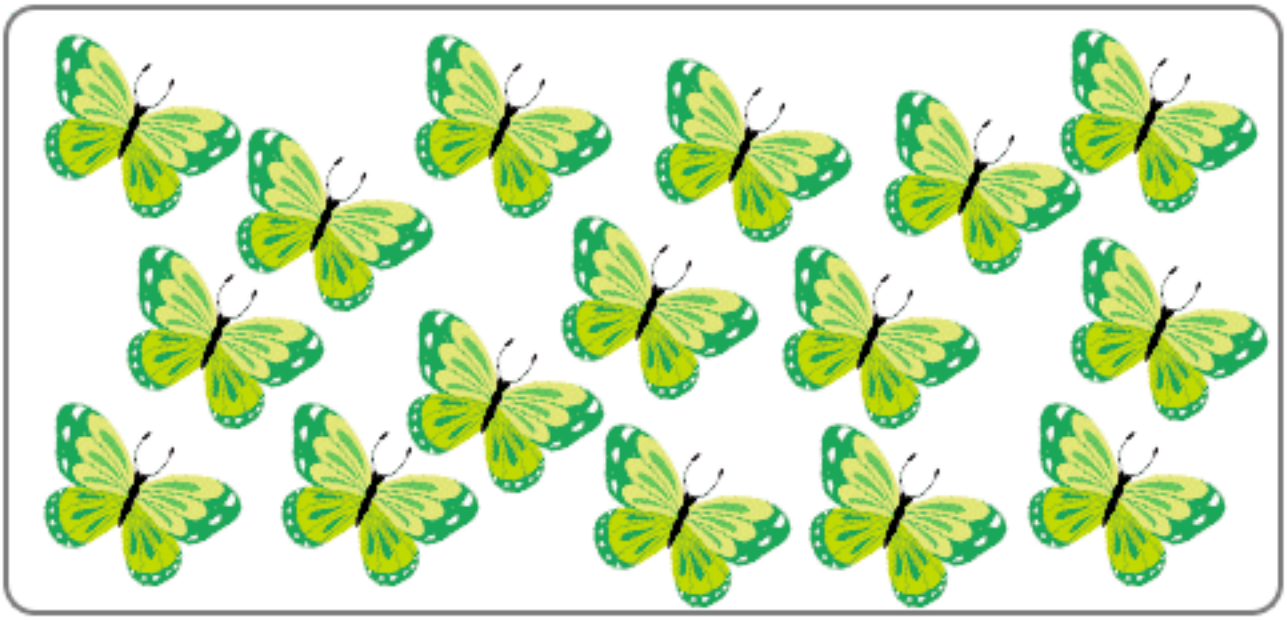

17 16 18 15

Nombre:_____

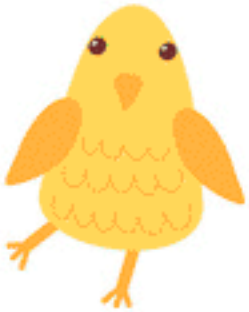

p__ l l i t__

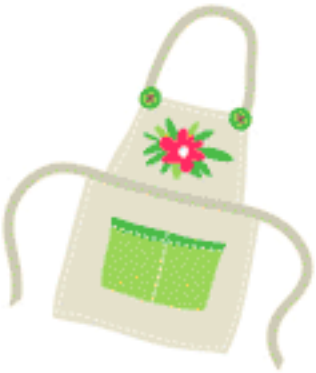

d__ l__ n t__ l

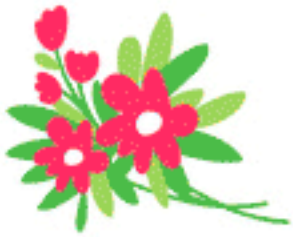

f l__ r__ s

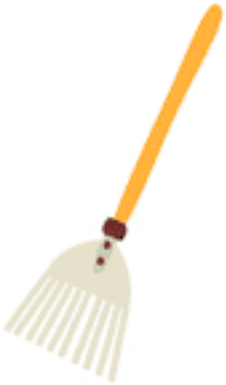

r__ s t r__ l l__

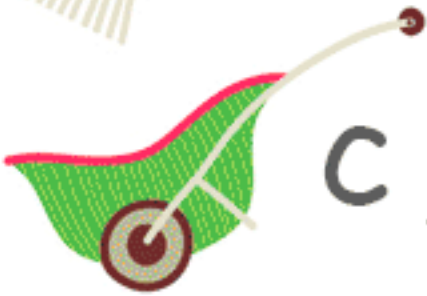

c__ r r__ t__ l l__

Nombre:_____

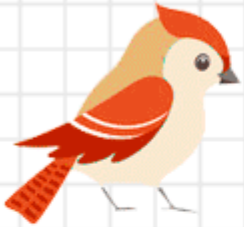

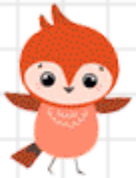

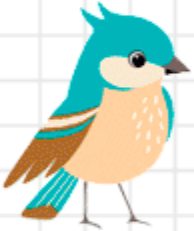

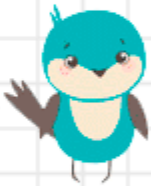

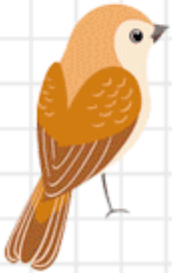

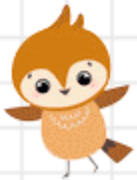

Nombre: _____

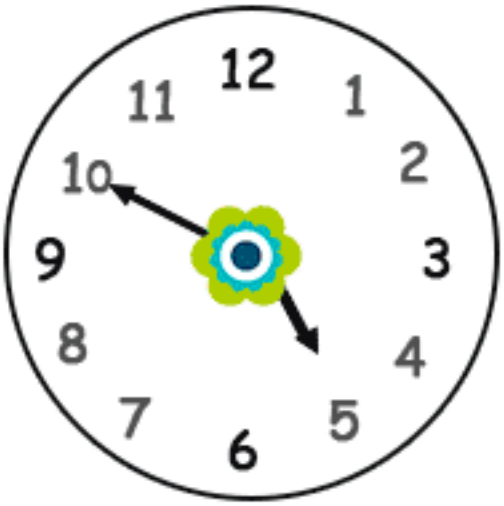

Relaciona con una flecha, cada reloj con su hora en digital.

20:05

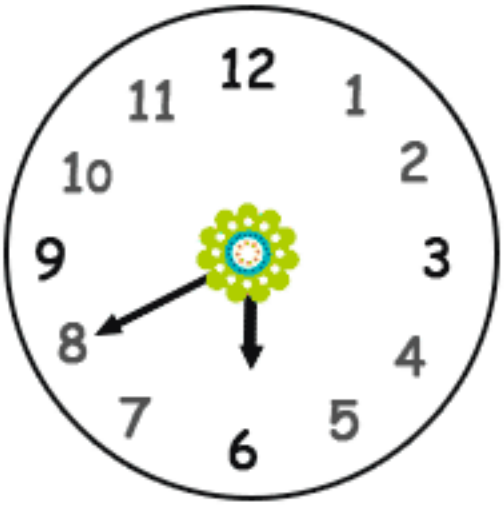

17:50

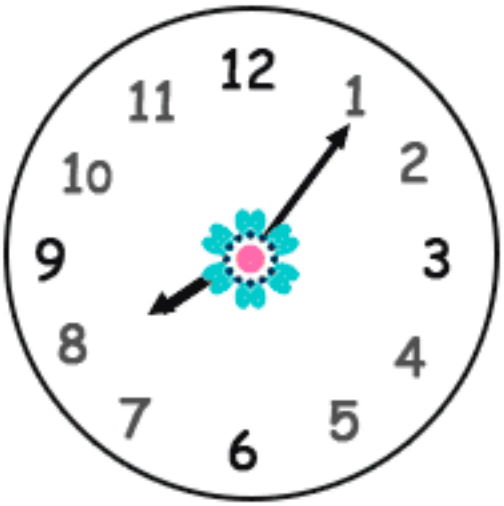

18:40

Nombre:_____

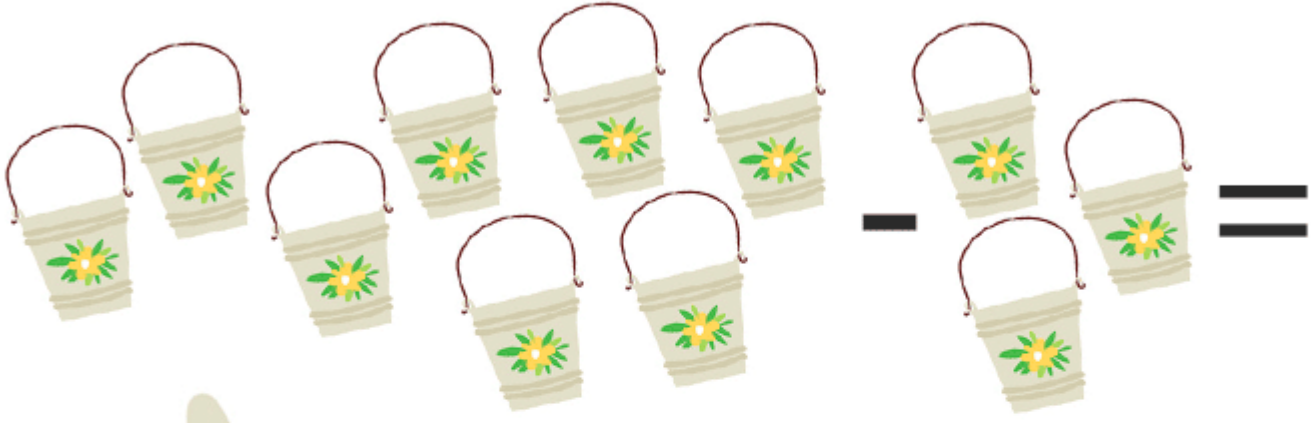

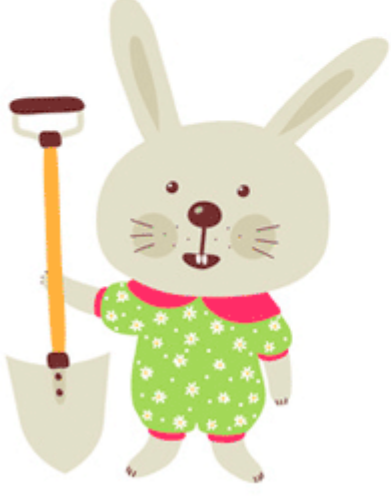

8 - 7 =

9 - 4 =

9 - 6 =

7 - 1 =

7 - 1 =

8 - 5 =

7 - 6 =

9 - 1 =

edu fichas

Nombre:_____

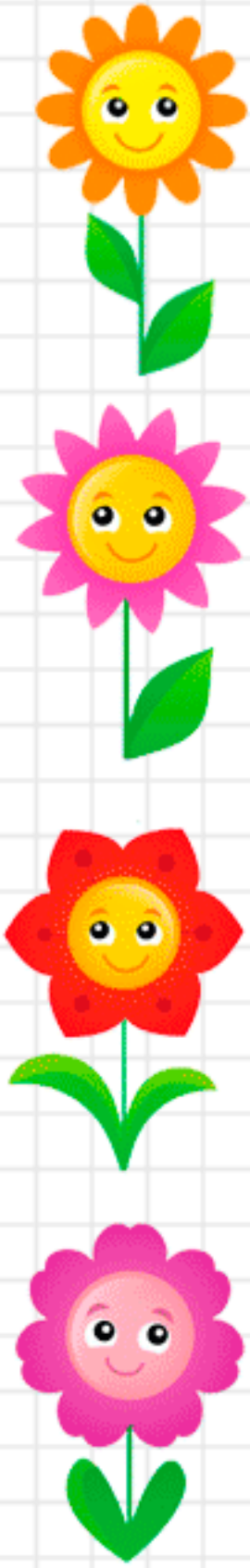

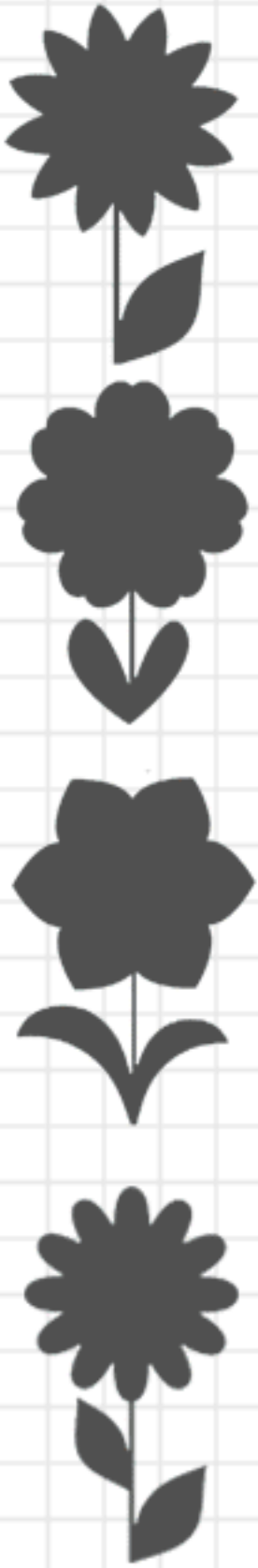

Nombre:_____

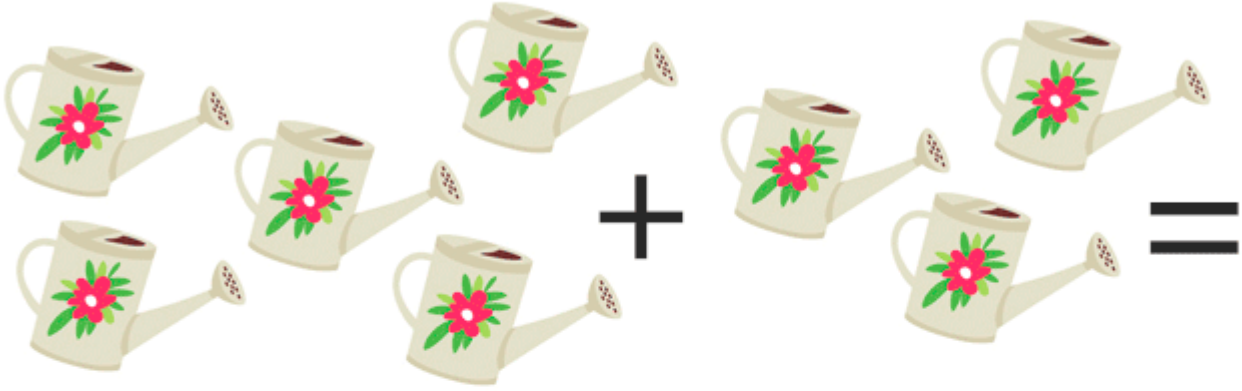

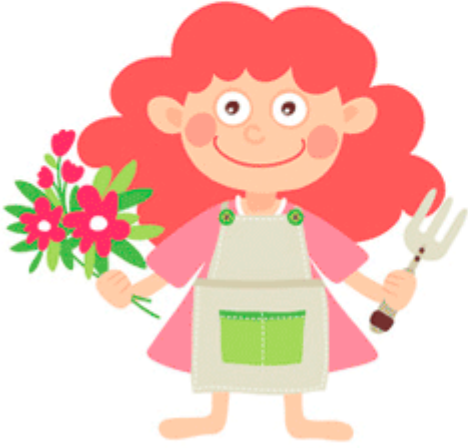

4 + 7 =	1 + 5 =
5 + 8 =	9 + 3 =
3 + 1 =	8 + 6 =
5 + 9 =	5 + 7 =

Nombre:_____

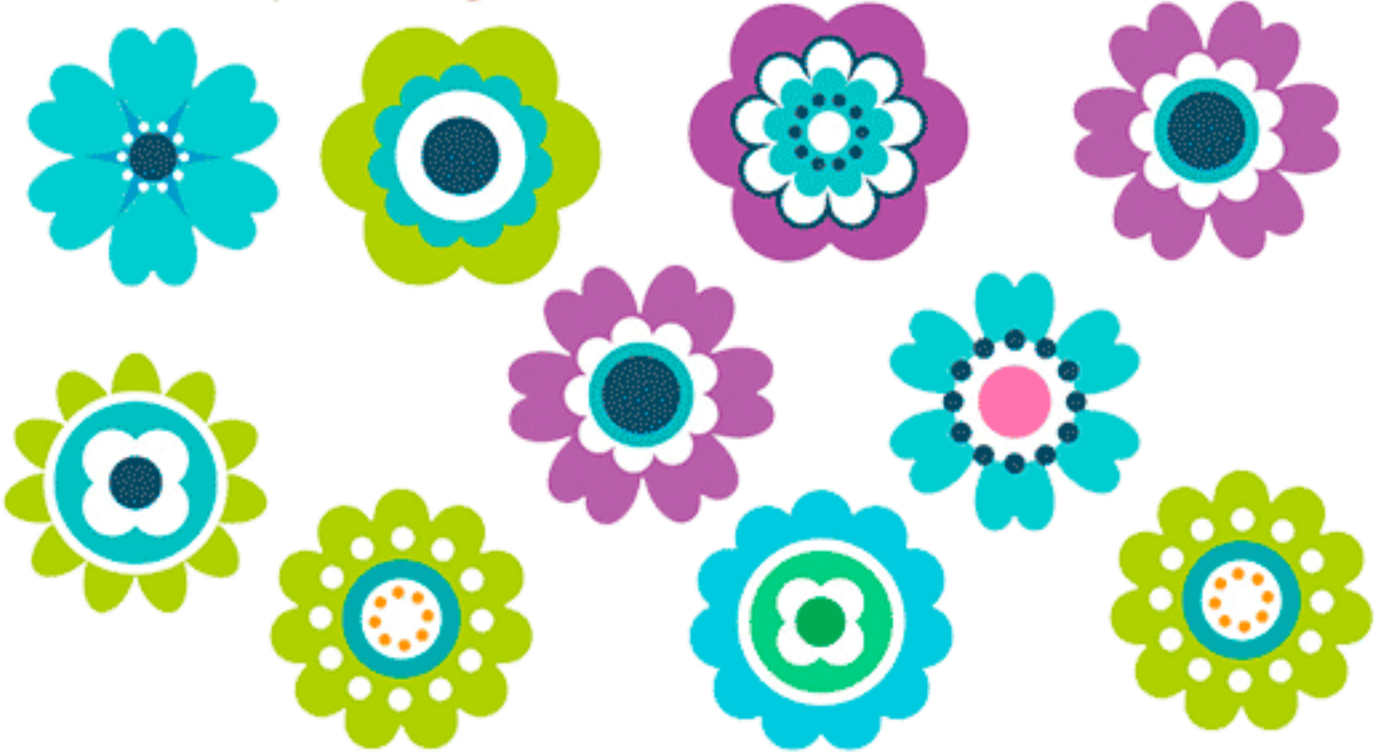

Rodea los que son iguales:

Rodea los que son diferentes (no hay otro igual):

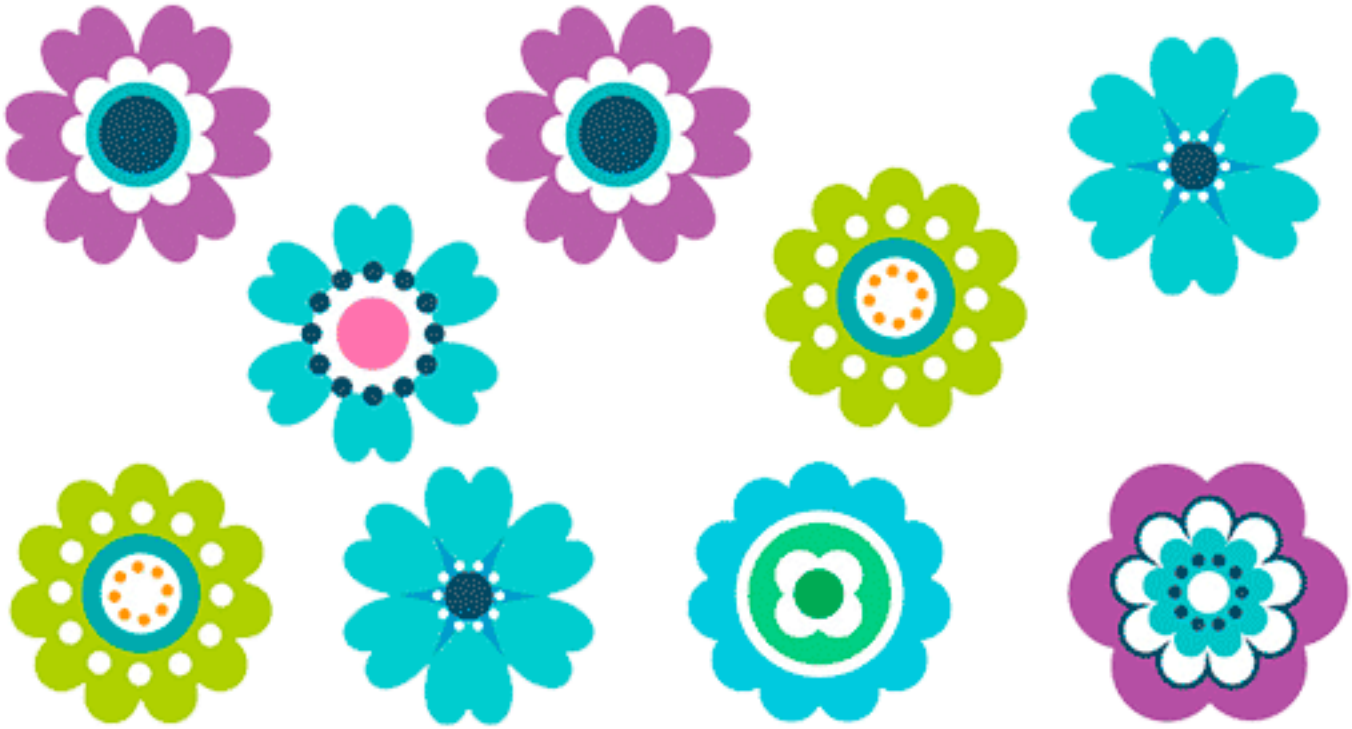

Nombre:_____

8 12 15

7

2

20 10

edu fichas

Nombre:_____

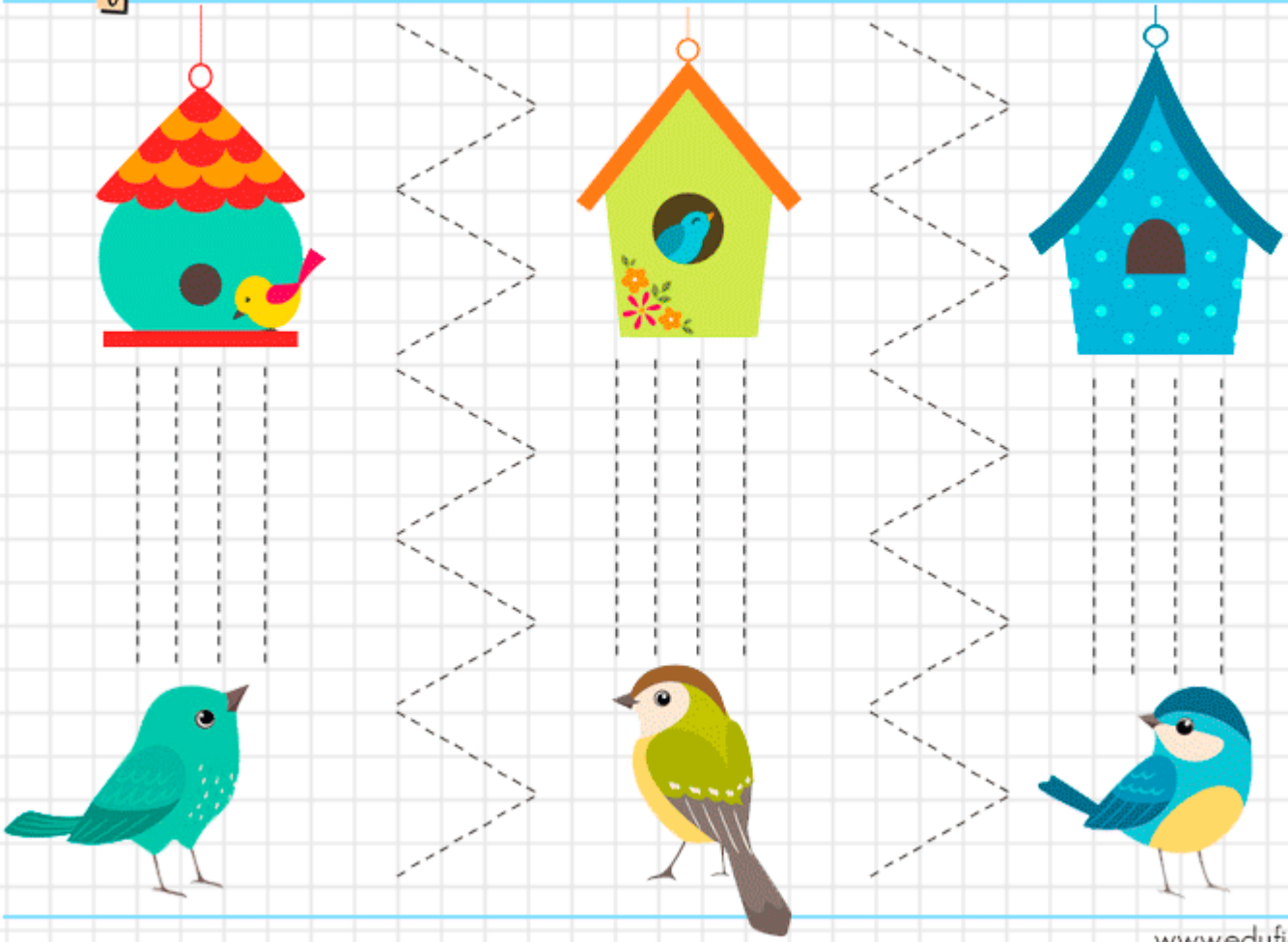

Nombre:_____

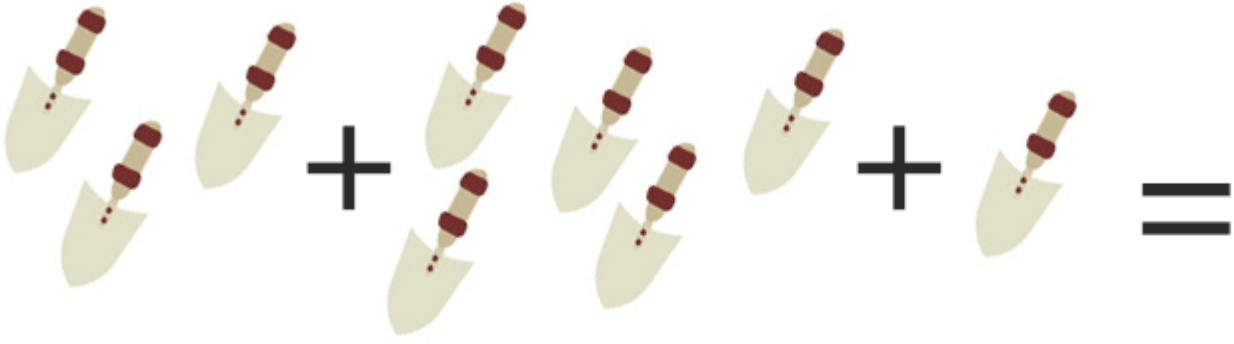

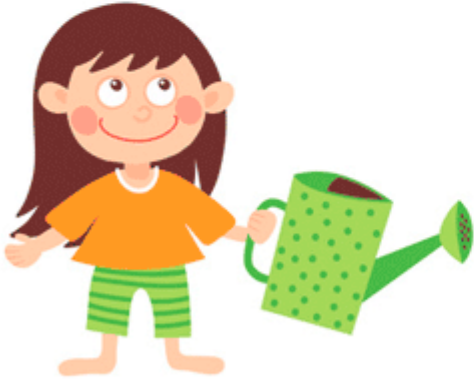

3 + 6 =	2 + 9 =
4 + 9 =	7 + 9 =
6 + 3 =	9 + 8 =
8 + 1 =	4 + 6 =

Nombre: _____

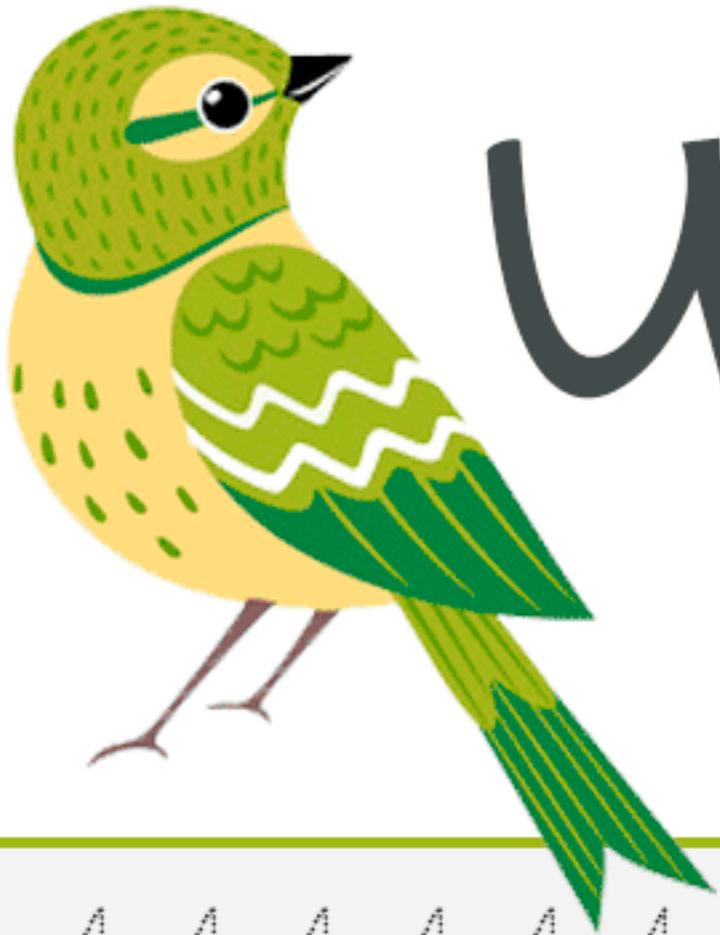

Los números

uno

1

1 1 1 1 1 1 1

1 1 1 1 1 1 1

1 1 1 1 1 1 1

Nombre: _____

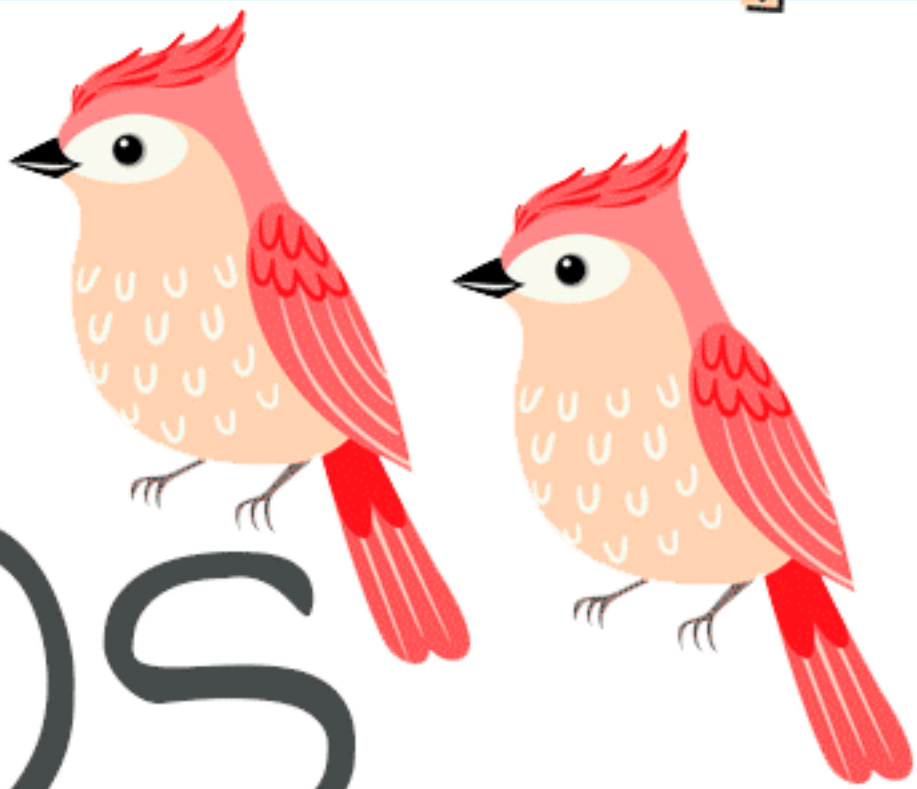

Los números

dos

2 2 2 2 2 2

2 2 2 2 2 2

2 2 2 2 2 2

2

Nombre: _____

Los números

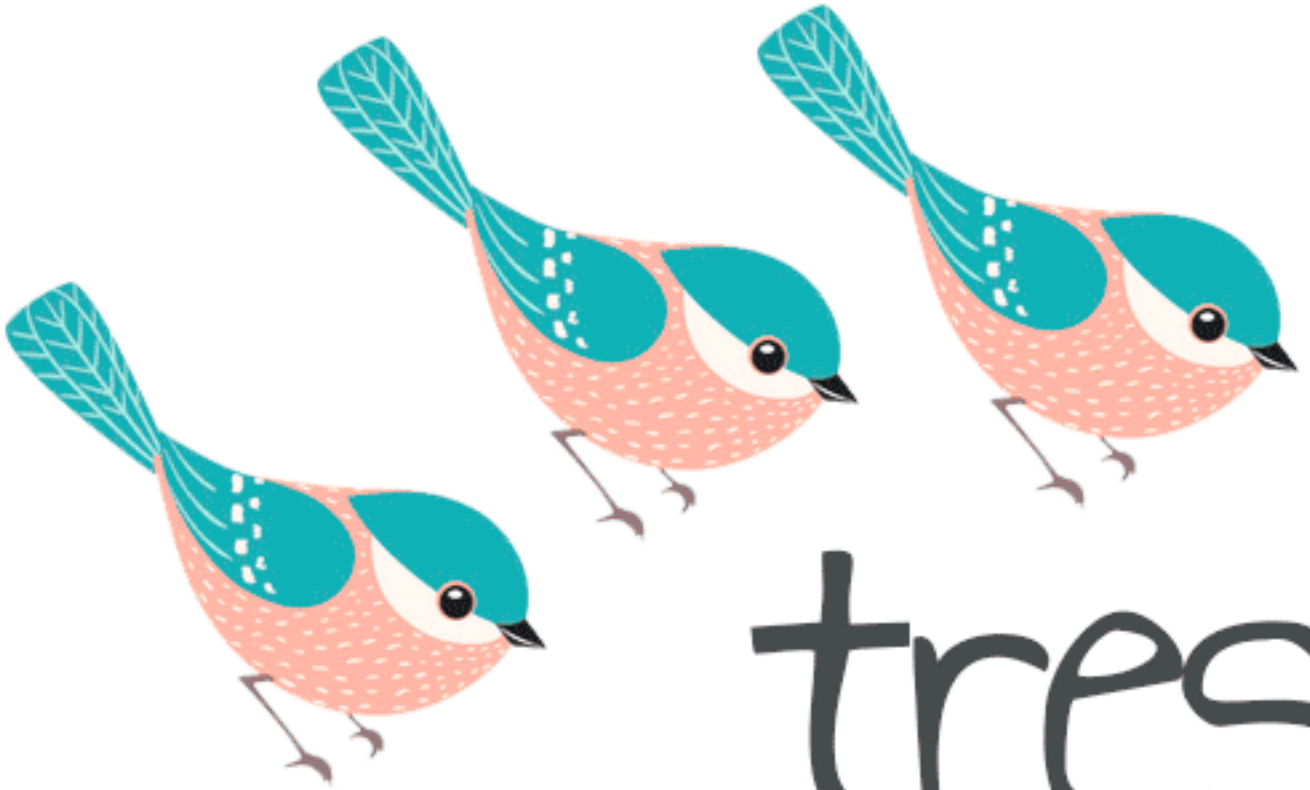

tres

3 3 3 3 3 3

3 3 3 3 3 3

3 3 3 3 3 3

3

Nombre: _____

Los números

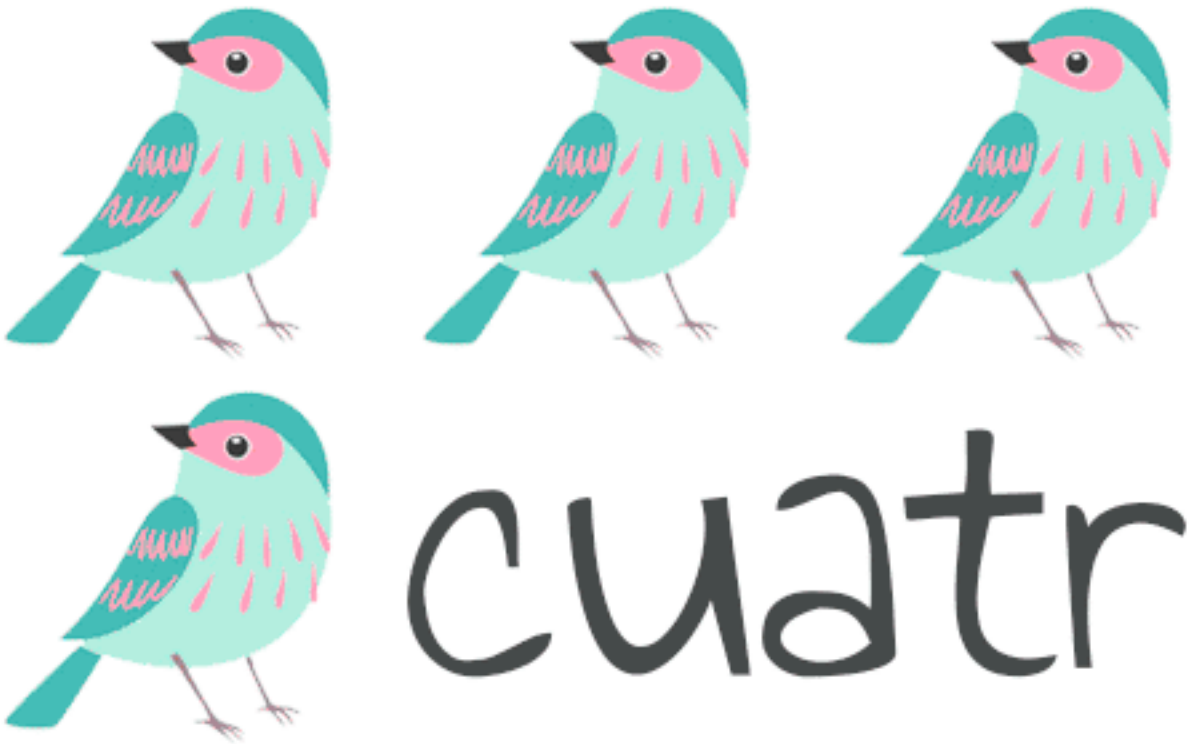

cuatro

4 4 4 4 4 4

4 4 4 4 4 4

4 4 4 4 4 4

4

Nombre: _____

Los números

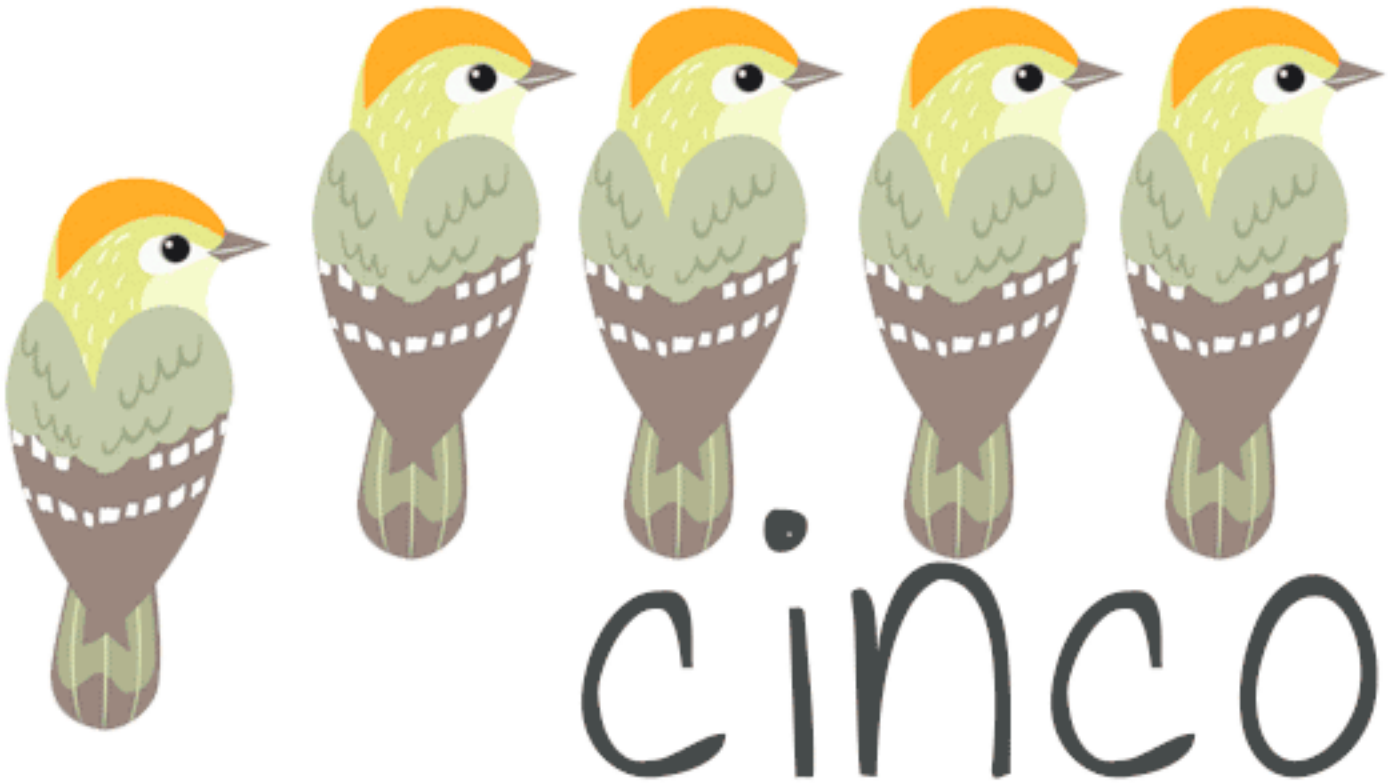

5 5 5 5 5 5

5 5 5 5 5 5

5 5 5 5 5 5

5

Nombre: _____

Los números

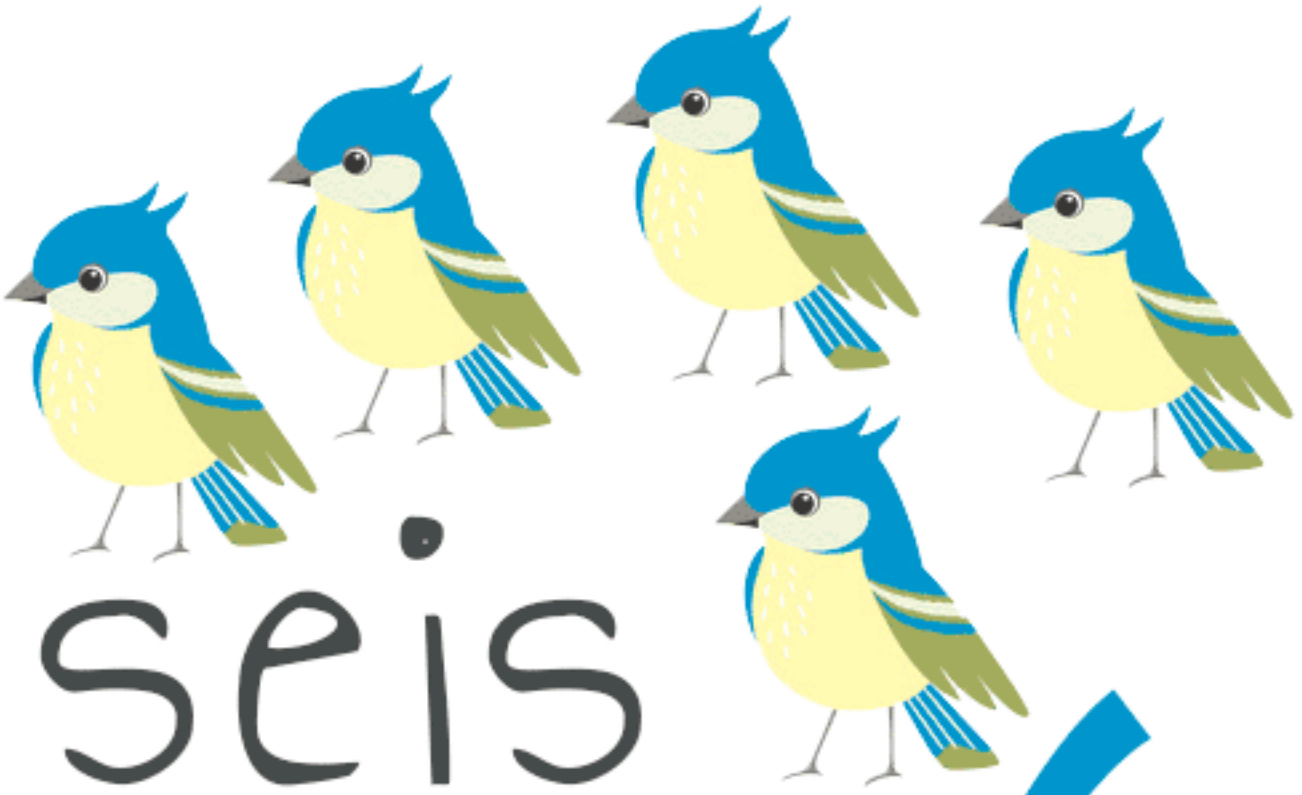

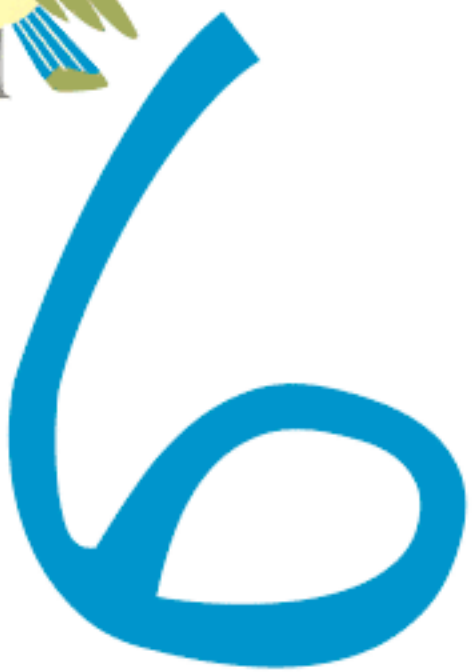

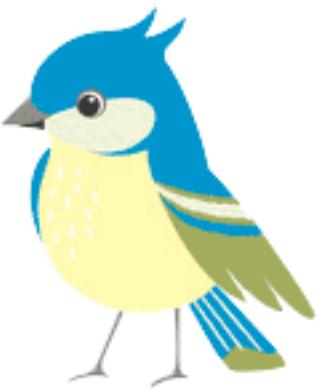

seis

6 6 6 6 6 6

6 6 6 6 6 6

6 6 6 6 6 6

Nombre: _____

Los números

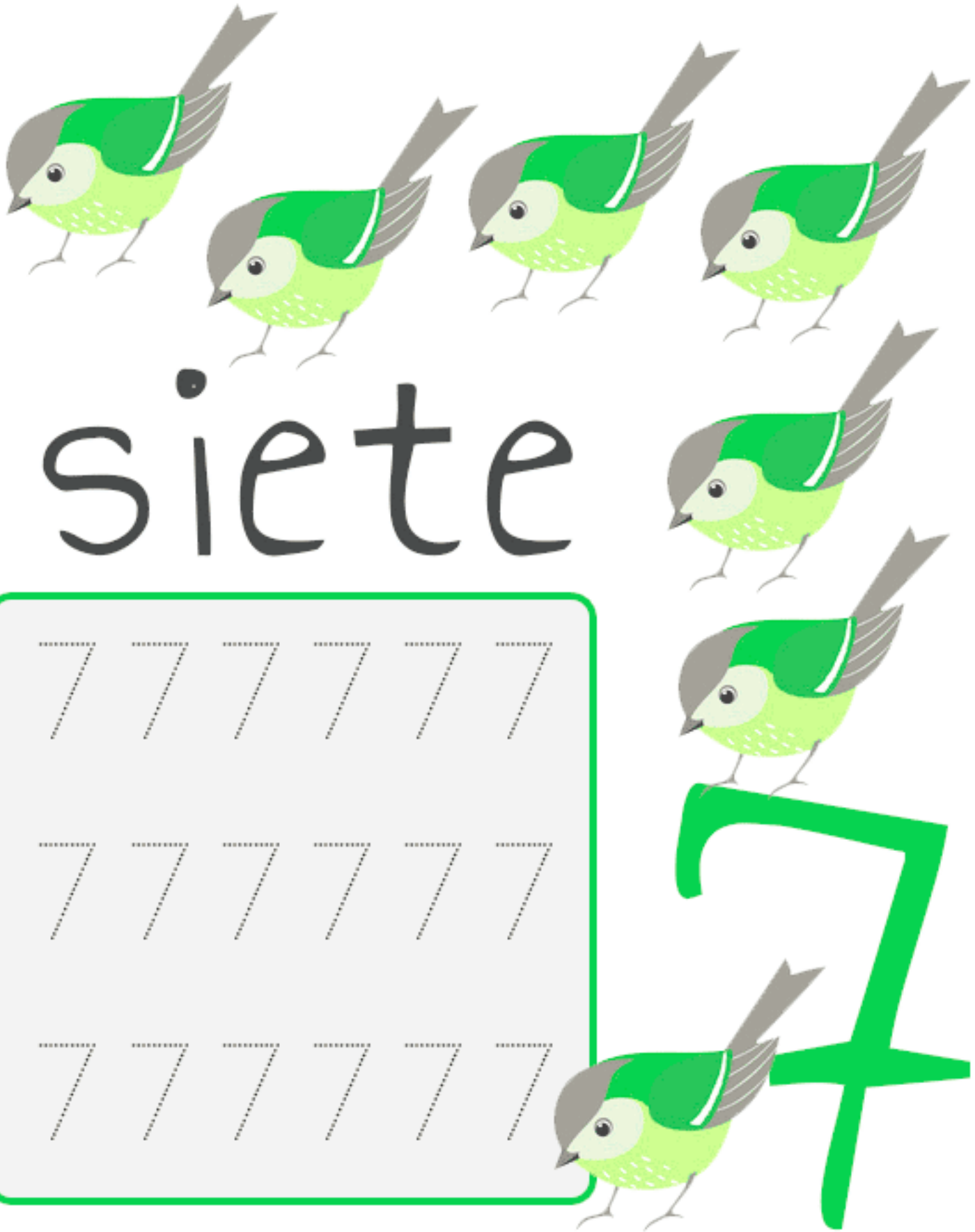

Nombre: _____

Los números

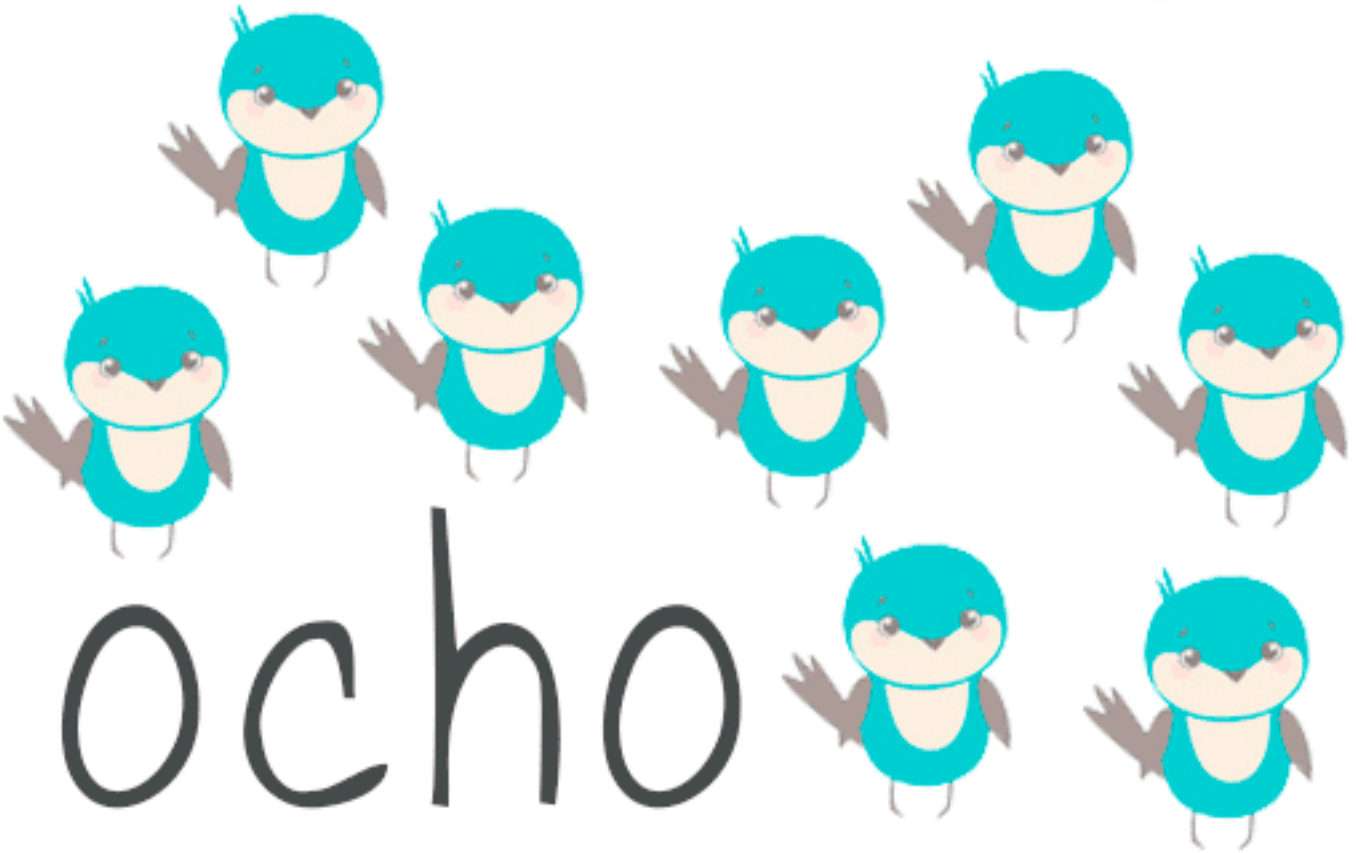

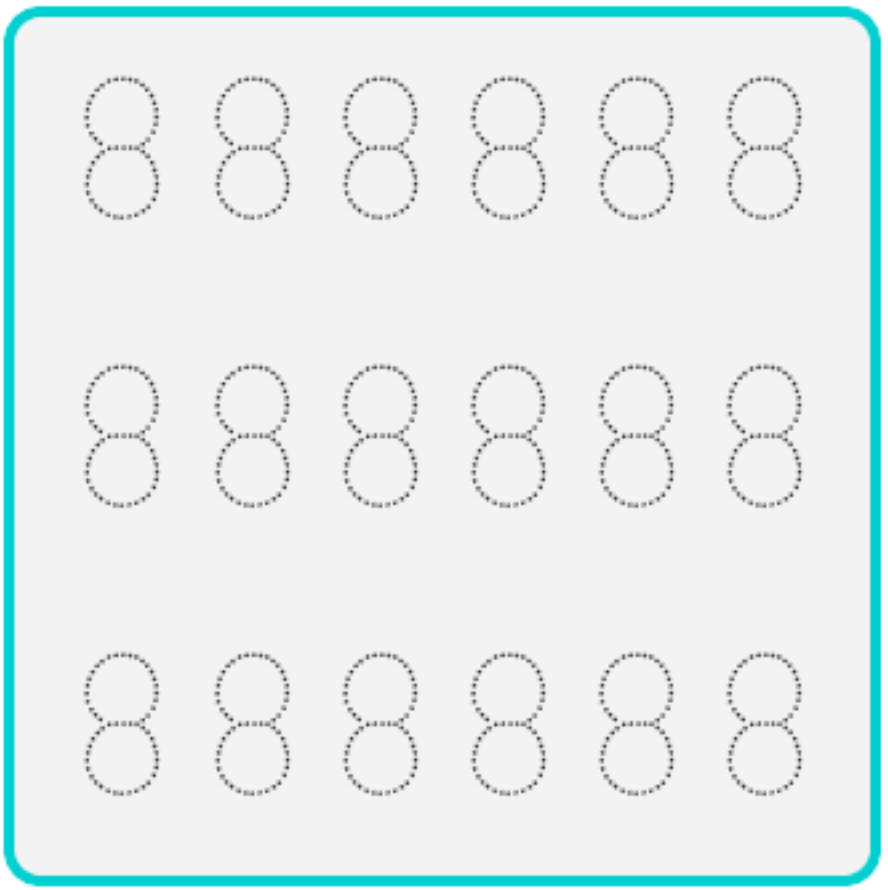

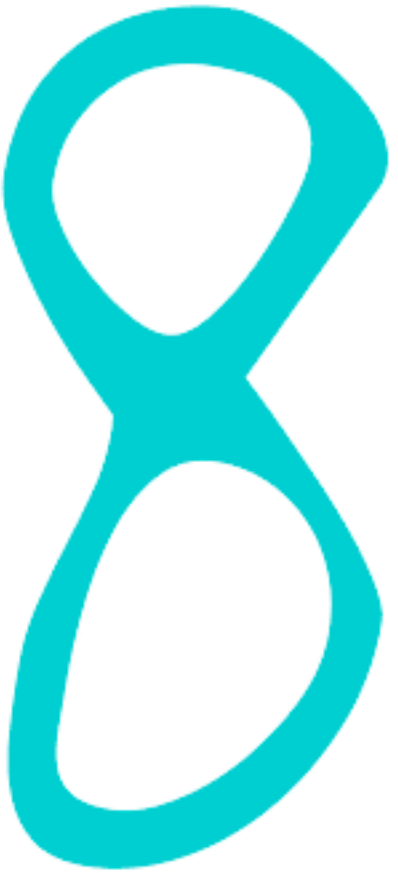

ocho

Nombre: _____

Los números

nueve

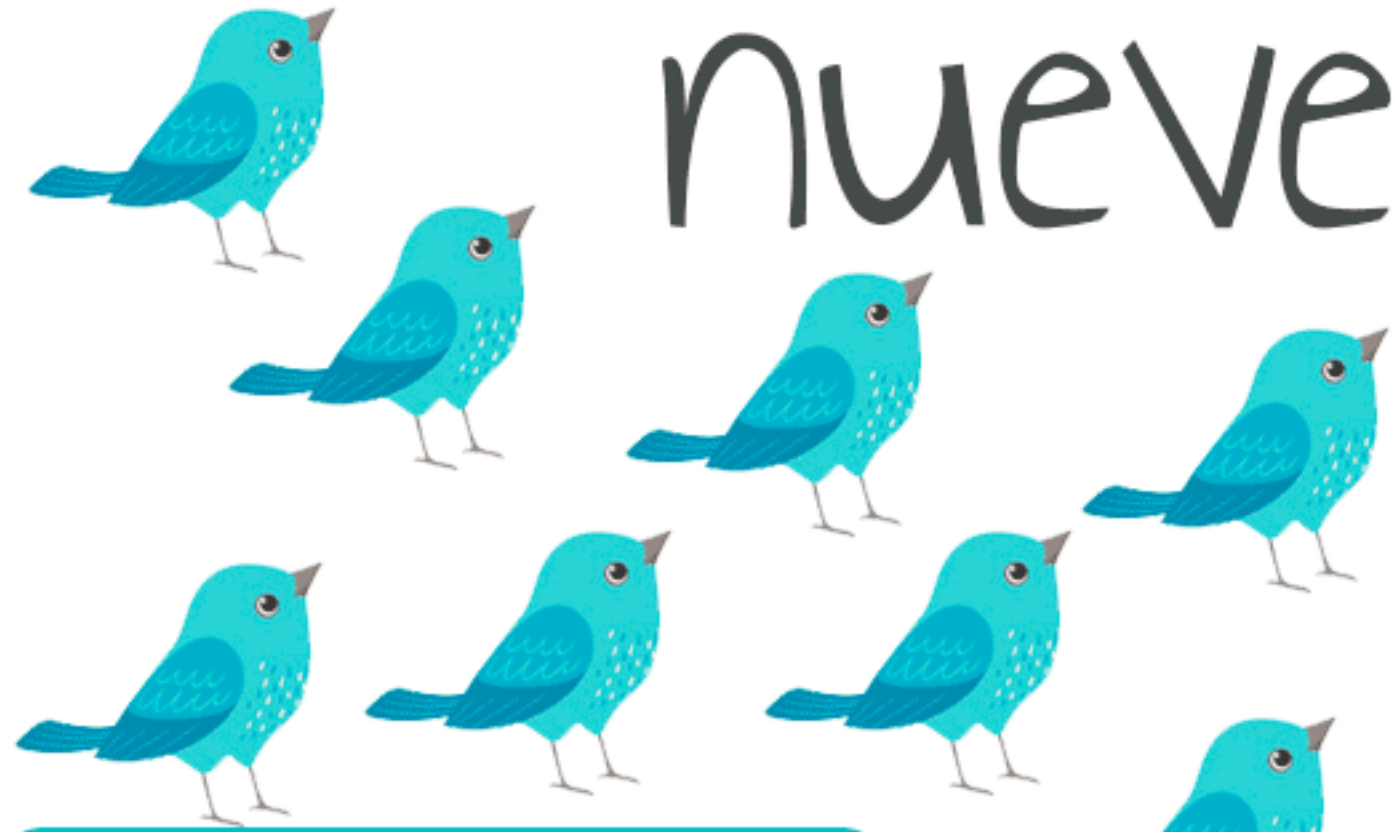

9 9 9 9 9 9

9 9 9 9 9 9

9 9 9 9 9 9

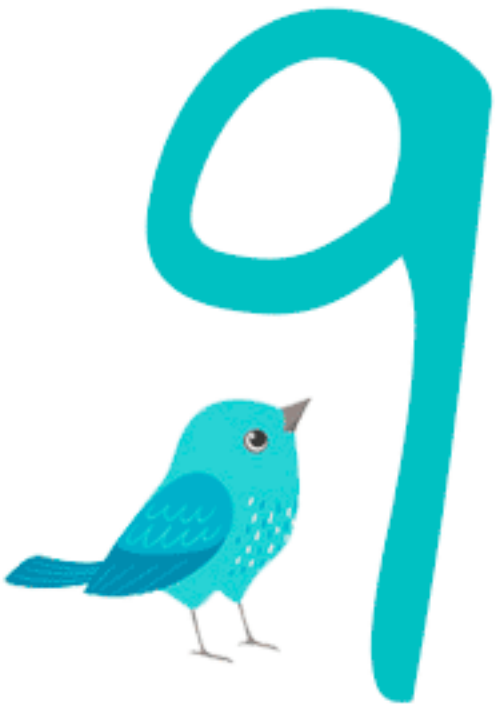

edufichas
Recursos educativos
www.edufichas.com